LES TRAINS

valeur 3 points

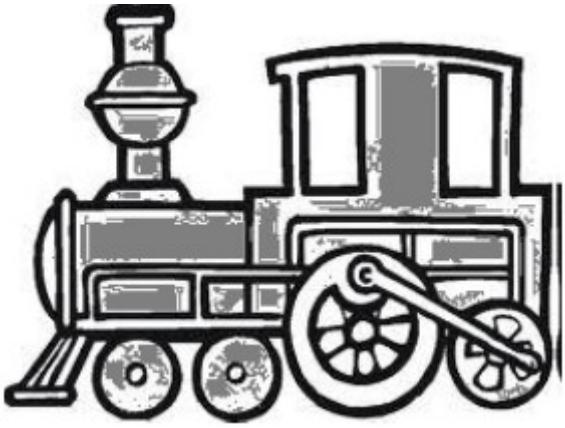

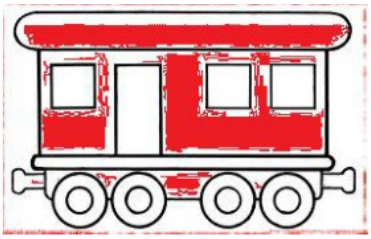

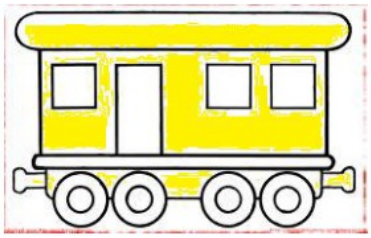

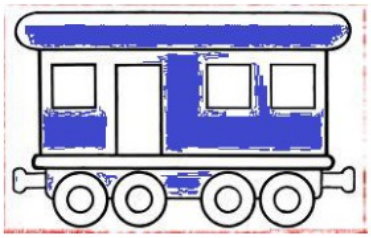

Chaque locomotive tire trois wagons, un de chaque couleur.

Combien de trains différents peut-on fabriquer ?

Représentez tous les trains possibles.

LOGIQUE – Grande Section